The 3 times-table

1 Complete the multiplications.

a)

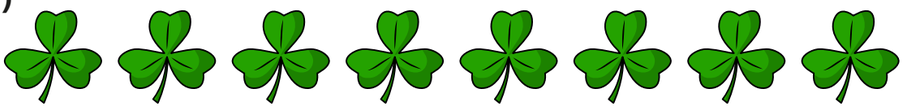

8 × 3 = 24

b)

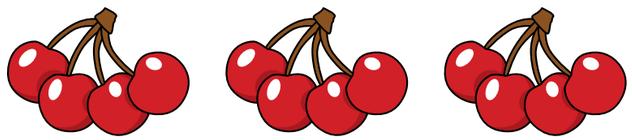

3 × 4 = 12

2

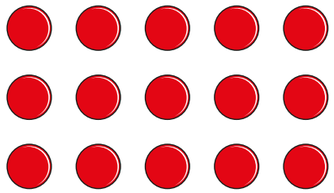

Dani makes an array using counters.

Write two multiplication and two division facts represented by the array.

3 × 5 = 15

5 × 3 = 15

15 ÷ 3 = 5

15 ÷ 5 = 3

3 Complete the number sentences.

a) 6 × 3 = 18

b) 3 × 9 = 27

c) 33 ÷ 11 = 3

d) 15 ÷ 3 = 5

e) 12 × 3 = 36

f) 0 × 3 = 0

4 Complete the number sentences.

a) 2 × 3 = 6

4 × 3 = 12

8 × 3 = 24

b) 6 = 3 × 2

12 = 3 × 4

18 = 3 × 6

What patterns do you notice?

5 Write <, > or = to compare the statements.

a) 33 ÷ 11 = 3

b) 27 > 30 ÷ 3

c) 9 ÷ 3 < 3 x 6

d) 6 x 3 > 6 ÷ 3

e) 3 x 6 > 18 ÷ 3

f) 0 x 3 < 3 ÷ 3

© White Rose Maths 2019

6 Colour all the numbers in the 3 times-table.

1	2	3	4	5	6	7	8	9	10
11	12	13	14	15	16	17	18	19	20
21	22	23	24	25	26	27	28	29	30
31	32	33	34	35	36	37	38	39	40
41	42	43	44	45	46	47	48	49	50

What two patterns do you notice?

7 Work out the missing values in each bar model.

a)

18					
3	3	3	3	3	3

b)

36		
12	12	12

8 Mo has 7 packets of 3 stickers.

Eva has 3 packets of 9 stickers.

Who has the greatest number of stickers? Eva

9 **a)** Complete the multiplications.

Are the answers odd or even? Tick your answer.

	odd	even
1 × 3 = 3	✓	
2 × 3 = 6		✓
3 × 3 = 9	✓	
4 × 3 = 12		✓

b) What would the next multiplication be?

5 × 3 = 15

c) What do you notice about the products?

d) Will the product of 11 × 3 be odd or even? Odd

10 Use the fact that 12 × 3 = 36 to work out the calculations.

13 × 3 = 39

3 × 15 = 45

14 × 3 = 42

24 × 3 = 72

How did you work this out?

Did you find the answers in the same way as your partner?

© White Rose Maths 2019

Multiply by 4

1 Complete the sentences.

a)

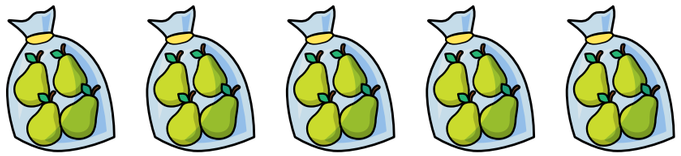

There are 5 bags of pears.

There are 4 pears in each bag.

There are 20 pears in total.

b)

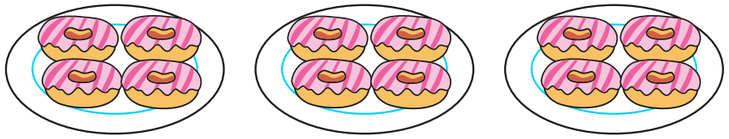

There are 3 plates.

There are 4 doughnuts on each plate.

There are 12 doughnuts in total.

2

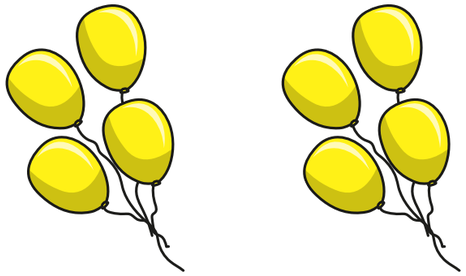

Complete the multiplication.

2 × 4 = 8

3

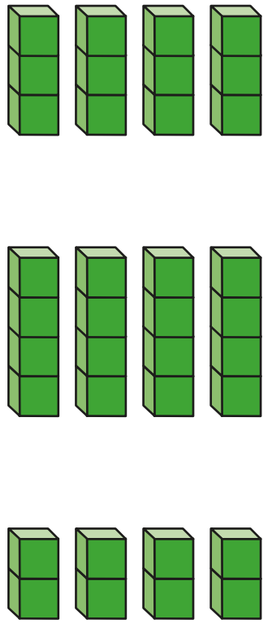

Match the representations to the number sentences.

Complete the number sentences.

4 × 2 = 8

4 × 3 = 12

4 × 4 = 16

4

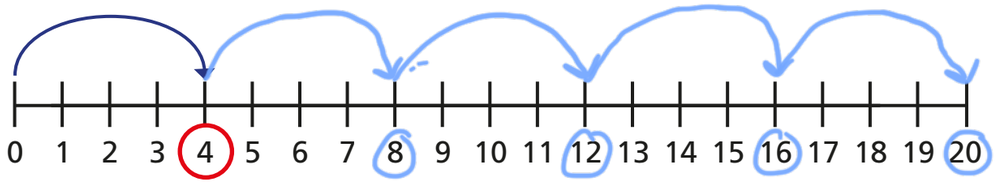

Starting from zero, circle the numbers in the 4 times-table.

The first one has been done for you.

© White Rose Maths 2019

5

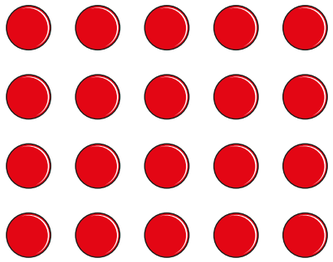

Esther makes this array.

What multiplication facts does the array represent?

Complete the multiplications.

4 × 5 = 20

5 × 4 = 20

6

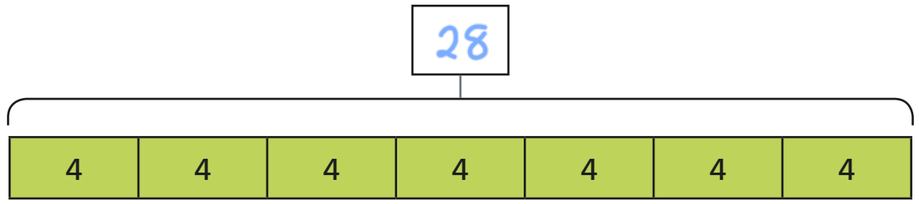

Fill in the missing number.

What multiplication is represented?

Complete the multiplication.

7 × 4 = 28

7

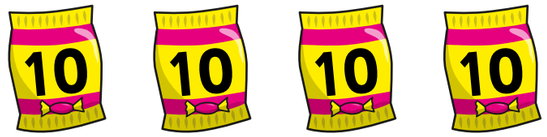

Teddy has 4 bags of 10 sweets.

How many sweets does Teddy have?

Teddy has 40 sweets.

8

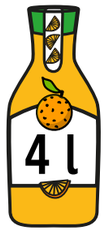

A bottle contains 4 litres of juice.

Mrs Wilson needs 30 litres of juice for a party.

She has 12 bottles.

Does she have enough juice?

12 × 4 = 48

Yes

9

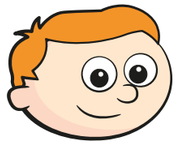

To multiply by 4, you take the number you are multiplying and double it twice.

Do you agree with Ron? Yes

Explain your answer.

4 = 2 × 2

© White Rose Maths 2019

Divide by 4

1

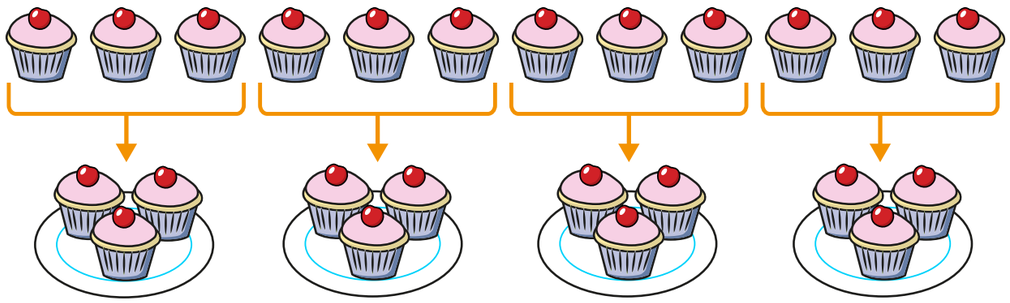

Here are 12 cakes.

Complete the sentences.

There are [4] plates.

Each plate has [3] cakes.

12 shared into [4] equal groups is [3]

2

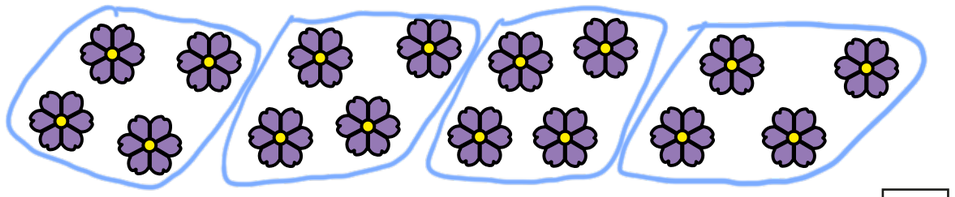

Circle groups of 4 flowers.

a) How many groups of 4 flowers did you make? [4]

b) Complete the sentence.

There are [4] groups of 4 in 16

3

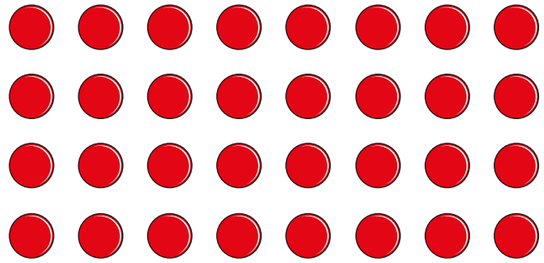

Eva makes an array with 32 counters.

a) How many groups of 4 are in the array? [8]

b) Use this to complete the division sentence.

32 ÷ 4 = [8]

4

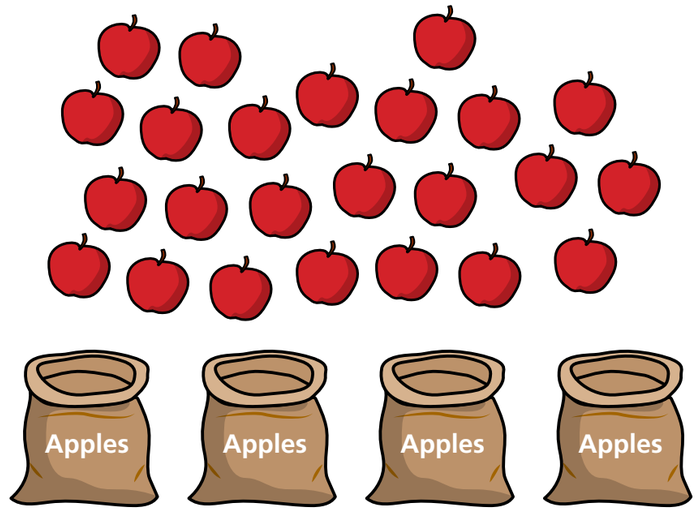

A farmer has 24 apples.

He wants to pack the apples equally into 4 bags.

How many apples will be in each bag?

[24] ÷ [4] = [6]

There will be [6] apples in each bag.

© White Rose Maths 2019

5

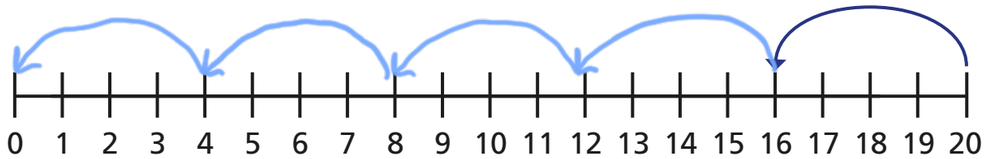

There are 20 muffins.

4 muffins fit in 1 box.

Use the number line to work out how many boxes can be filled.

[5] boxes of muffins can be filled.

6 Alex is trying to divide 48 by 4

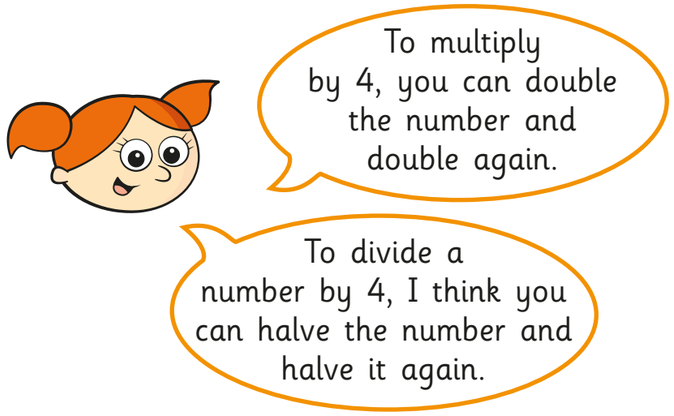

Divide the array to show that Alex's method works.

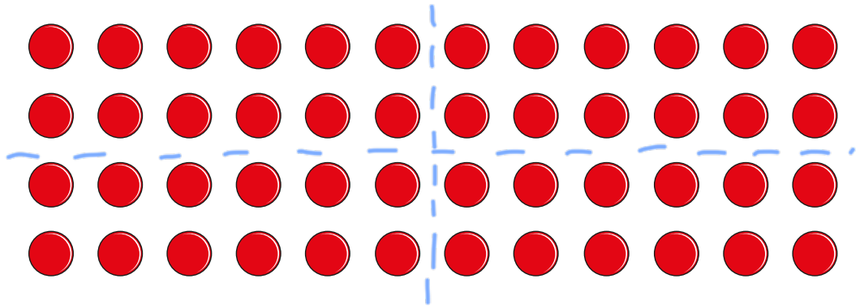

Does Alex's method always work?

7 Complete the bar model.

44			
11	11	11	11

Complete the division statement to match the bar model.

44 ÷ [4] = [11]

8 Mo is working out whether numbers divide equally by both 2 and 4

Complete the table and continue the pattern.

The first one has been done for you.

Number	Divided equally by 2 is . . .	Divided equally by 4 is . . .
2	1	does not divide equally
4	2	1
6	3	does not divide equally
8	4	2
10	5	does not divide equally
12	6	3
14	7	does not divide equally
16	8	4

What do you notice?

Various answers.

© White Rose Maths 2019

The 4 times-table

1 Complete the multiplication.

a)

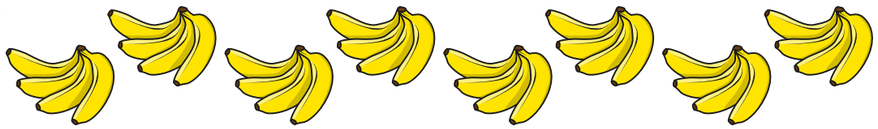

8 × 4 = 32

b)

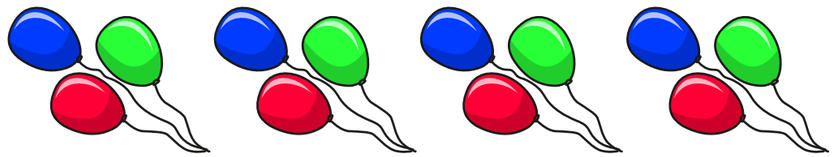

4 × 3 = 12

2 Complete the number sentences.

a) 6 × 4 = 24

b) 4 × 3 = 12

c) 28 = 7 × 4

d) 4 × 12 = 48

e) 0 × 4 = 0

f) 4 × 9 = 36

g) 24 ÷ 4 = 6

h) 8 ÷ 4 = 2

i) 0 ÷ 4 = 0

j) 44 ÷ 11 = 4

k) 20 ÷ 4 = 5

l) 1 × 4 = 4

3

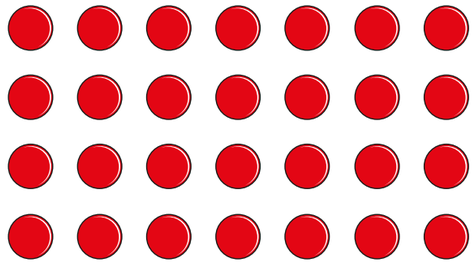

What multiplication and division statements does the array represent?

Complete the statements.

4 × 7 = 28

7 × 4 = 28

28 ÷ 7 = 4

28 ÷ 4 = 7

4 Complete the number sentences.

a) 2 × 4 = 8

4 × 4 = 16

8 × 4 = 32

b) 8 = 4 × 2

16 = 4 × 4

32 = 4 × 8

c) 3 × 4 = 12

3 × 8 = 24

3 × 12 = 36

What patterns do you notice?

© White Rose Maths 2019

5 Write <, > or = to compare the statements.

a) 48 ÷ 12 (=) 4

b) 36 (>) 40 ÷ 4

c) 16 ÷ 4 (<) 4 × 4

d) 4 ÷ 4 (<) 4 × 4

e) 1 × 4 (=) 4 × 1

f) 4 × 2 (=) 32 ÷ 4

6

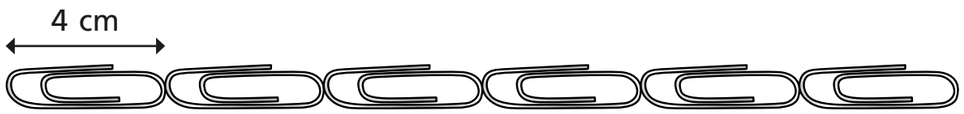

A paper clip is 4 cm long.

How long are 6 of these paper clips?

24cm

7

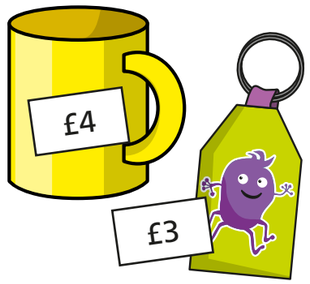

Dexter buys 10 mugs and 4 key rings.

How much money does he spend in total?

£52

8 The pictogram shows the animals a group of children have as pets.

Complete the pictogram.

Animal	Pictogram	Number of animals
cat	● ● ● ●	16
dog	○ ○ ○ ○ ○ ○ ○	28
bird	● ● ● ● ●	20
mouse	●	4

● = 4 animals

9

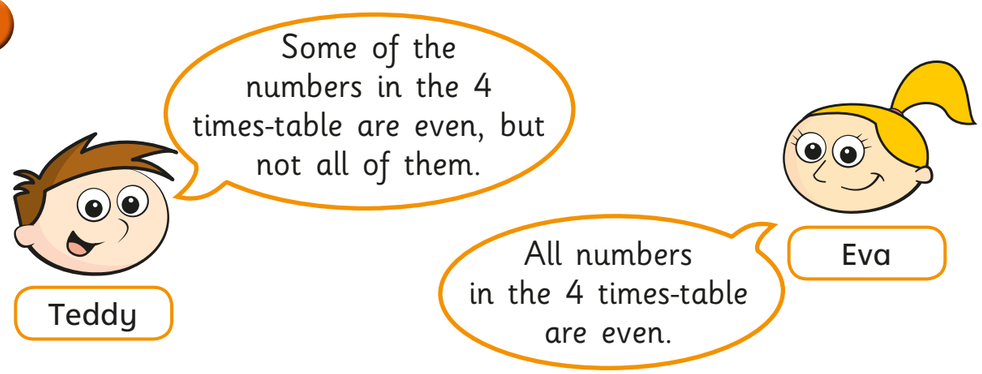

Who is correct? Eva

How do you know? Talk about it with a partner.

© White Rose Maths 2019

Multiply by 8

1 Complete the sentences.

a)

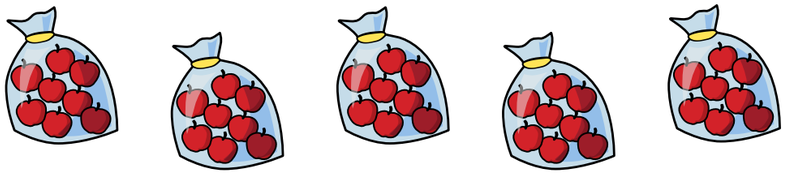

There are 5 bags of apples.

There are 8 apples in each bag.

There are 40 apples in total.

b)

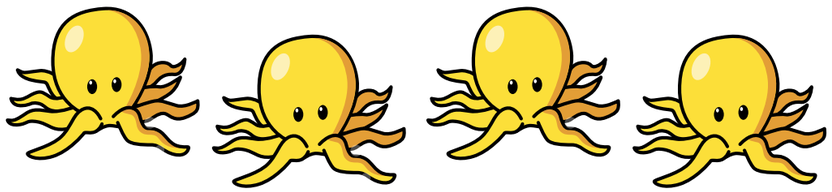

There are 4 octopuses.

There are 8 arms on each octopus.

There are 32 arms in total.

2

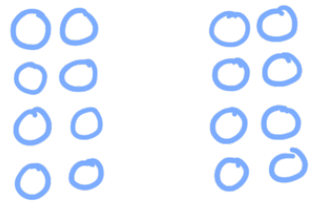

Use counters to represent 2 × 8

Draw your representation.

3 Work out how many cubes there are in total.

Complete the multiplication sentences.

a)

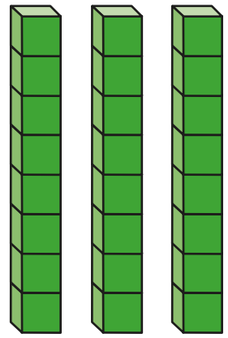

3 × 8 = 24

b)

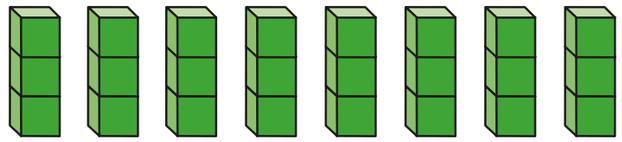

8 × 3 = 24

What is the same about your answers? What is different?

© White Rose Maths 2019

4

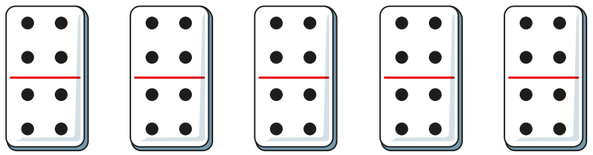

How many dots are there in total?

5 × 8 = 40

How many different ways can you work this out?

e.g. 8 + 8 + 8 + 8 + 8 = 40

10 × 4 = 40

5

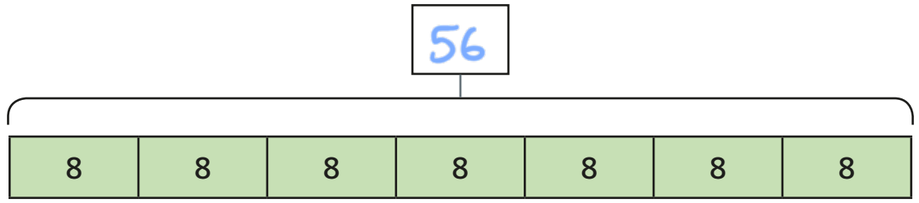

a) What multiplication is represented by the bar model?

7 × 8

b) Label the bar model with the whole.

c)

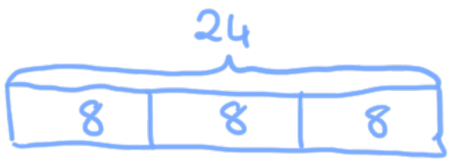

Draw a bar model to represent 3 × 8

6

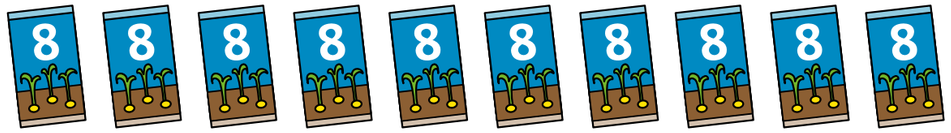

Whitney has 10 packets of seeds.

a) How many seeds does Whitney have in total?

80

b) Ron has 4 fewer packets than Whitney.
How many seeds does he have?

48

7

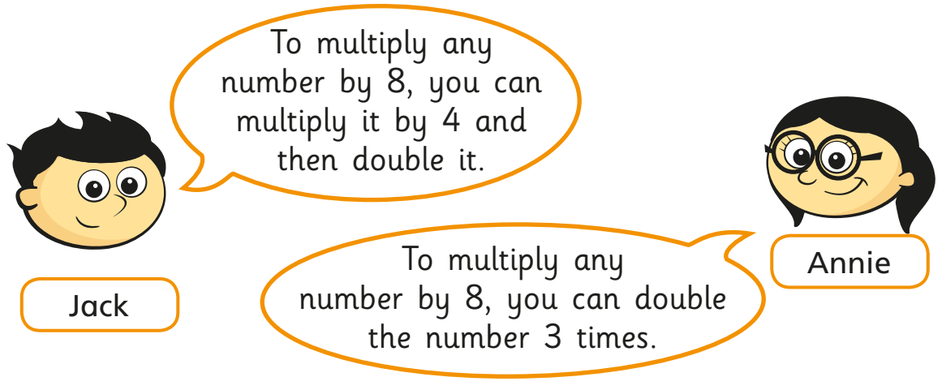

Jack and Annie are practising their 8 times-table.

a) Who do you agree with? Both

Talk about it with a partner.

b) Use both methods to work out these multiplications.

8 × 4 = 32 8 × 9 = 72 11 × 8 = 88

© White Rose Maths 2019